Name: _____ Date: _____

5-3 Home Link: Shaded and Unshaded Fractions

	Total Number of Equal Parts	Fraction Shaded	Fraction Unshaded	Unit Fraction
Sample: 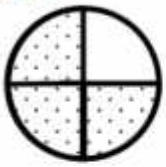	4	3/4	1/4	1/4
a. 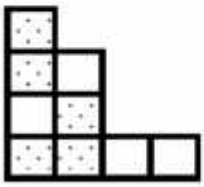				
b. 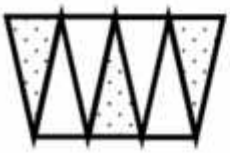				
c. 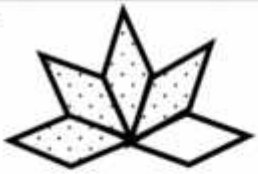				
d. 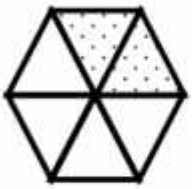				
e. 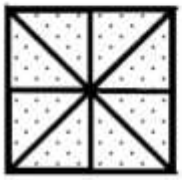				