2ND GRADE HOMEWORK

MARCH

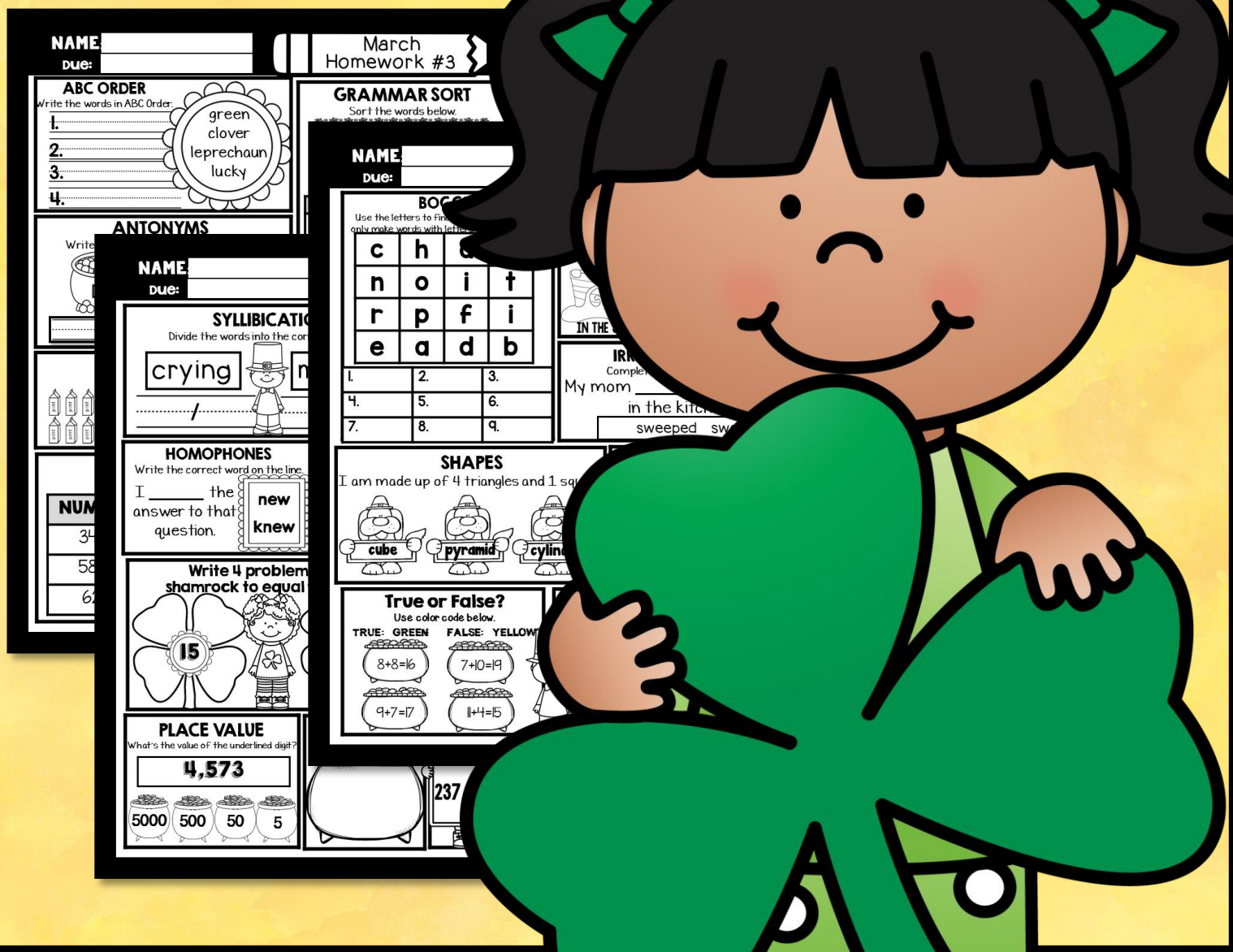

NAME: _____

Due: _____

March Homework #1

ER, IR, or UR

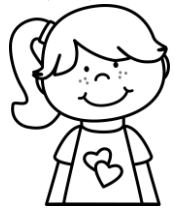

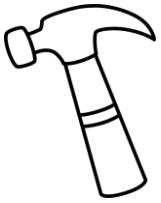

Write the letters for each picture.

_____ _____

_____ _____

INFERENCES

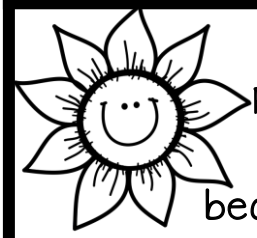

Read the sentence. What can you infer?

The flowers were starting to bloom because the weather was getting warmer.

_____

_____

_____

_____

ADJECTIVES

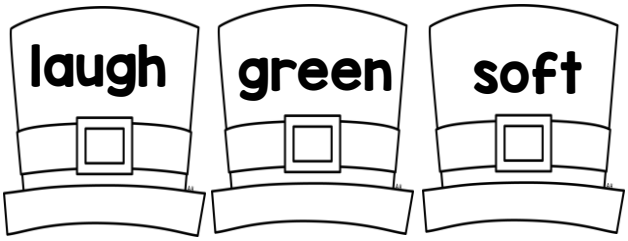

Color the ADJECTIVES below.

SHADES OF MEANING

Write the 2 other shades of meaning for each word.

little leap jump tiny

hop		
small		

EXPANDED FORM

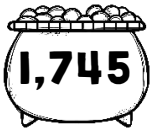

Write the expanded form for each number.

1. _____ + _____ + _____ + _____ = _____

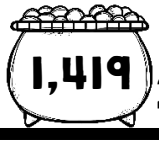

2. _____ + _____ + _____ + _____ = _____

PERIMETER

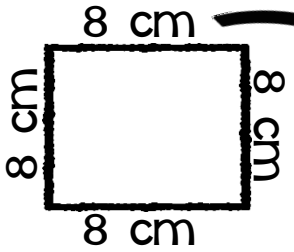

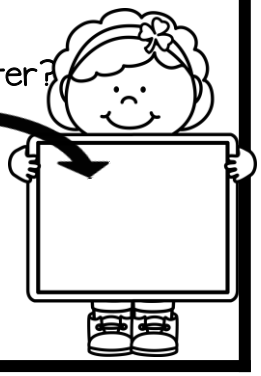

What is the perimeter?

ADD.

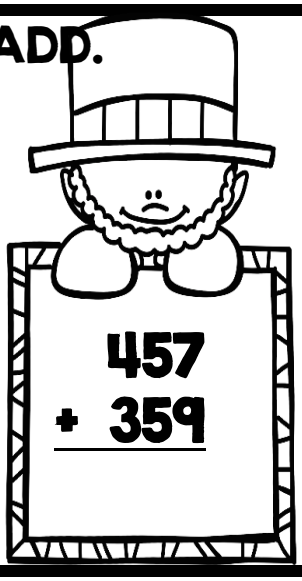

AREA

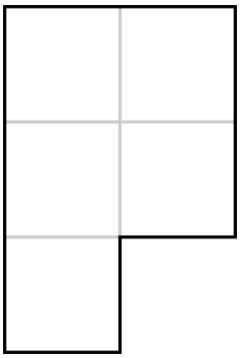

The area of the shape is...

Ⓐ 4

Ⓑ 5

Ⓒ 6

Ⓓ 7

ORDERING NUMBERS

Number the smallest value to greatest value, by writing 1, 2, and 3.

☐ 400 + 70 + 5

☐ 47 tens

☐ 457

Created by Teaching Second Grade

NAME:

Due:

March Homework #2

SYLLIBICATION

Divide the words into the correct syllables.

crying

/

mistake

/

CONTRACTIONS

Write the contraction below.

must not

HOMOPHONES

Write the correct word on the line.

I _____ the answer to that question.

new

knew

-ER and -EST ENDING

Complete the chart below.

WORD	-ER	-EST
sweet		
	sillier	

Write 4 problems in each shamrock to equal the number.

15

17

FRACTIONS

Color in to show the fraction.

$\frac{1}{2}$

PLACE VALUE

What's the value of the underlined digit?

4,573

5000 500 50 5

SHOW $3.25

ADDITION

Rewrite, then solve.

237 + 348

+ _____

Created by Teaching Second Grade

NAME:

Due:

March Homework #3

ABC ORDER

Write the words in ABC Order.

1.

2.

3.

4.

green
clover
leprechaun
lucky

GRAMMAR SORT

Sort the words below.

dry cloudy
window explore
break brother

nouns	verbs	adjectives

ANTONYMS

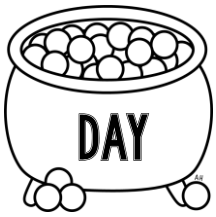

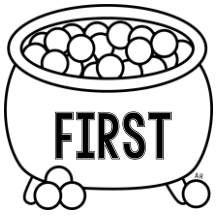

Write an antonym for each word below.

CAPACITY

Color in how many pints =

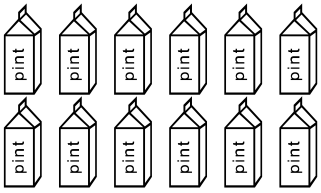

=

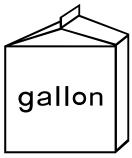

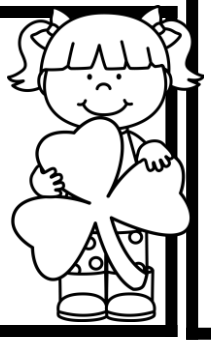

DIFFERENCE

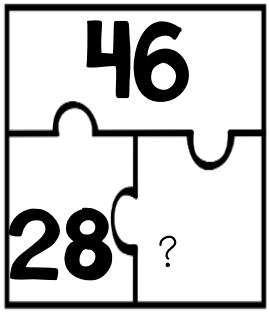

Solve the problem.

Work Space

10 MORE, 10 LESS, 100 MORE 100 LESS

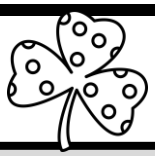

Complete the table.

NUMBER	10 less	10 more	100 less	100 more
347				
582				
621				

Created by Teaching Second Grade

NAME:

Due:

March Homework #4

BOGGLE

Use the letters to find words below. You can only make words with letters that are touching.

c	h	a	r
n	o	i	t
r	p	f	i
e	a	d	b

1.	2.	3.
4.	5.	6.
7.	8.	9.

IDIOMS

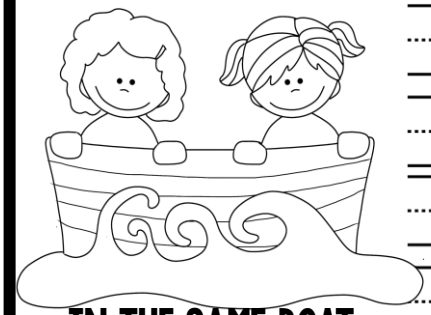

What does the idiom mean below?

IN THE SAME BOAT

IRREGULAR VERBS

Complete the sentence below.

My mom _____ the floor in the kitchen.

sweeped swept

SHAPES

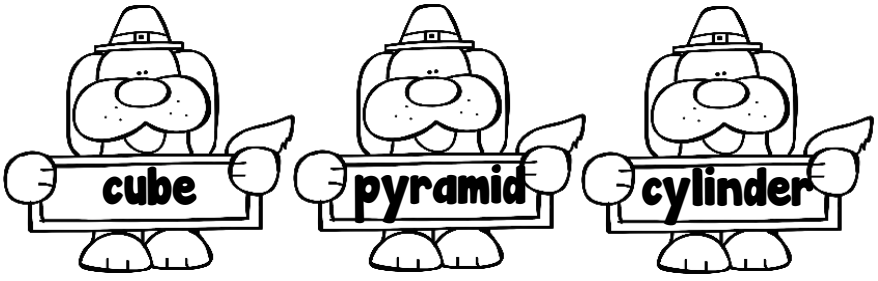

I am made up of 4 triangles and 1 square.

CHECK YOUR ANSWER.

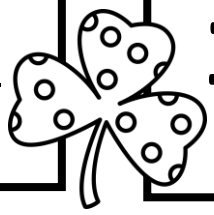

37
+ 56

- ____

True or False?

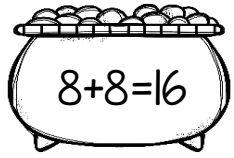

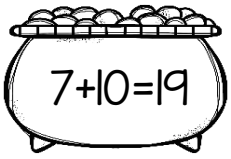

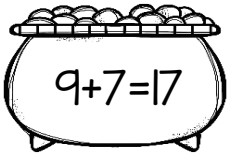

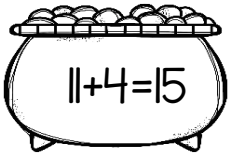

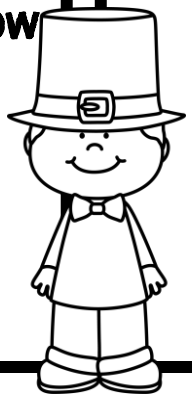

Use color code below.

TRUE: GREEN FALSE: YELLOW

ARRAYS

Draw an array to represent the word problem.

I see 4 rows of 5 pieces of candy. How many pieces of candy do I see? Draw an array.

Created by Teaching Second Grade

NAME:

Due:

March Homework #5

MULTIPLE MEANING WORDS

Write a sentence for each picture below.

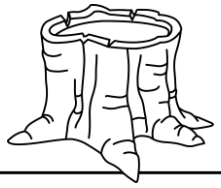

BARK

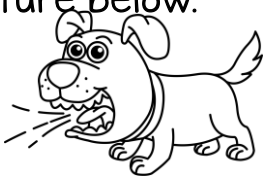

WORD FAMILIES

Write 3 words in the "oke" family.

1.

2.

3.

FIX THE SENTENCE.

i like to eat eggs bacon and pancakes for brekfast

3D SHAPES ~ FILL IN THE CHART.

shape	sides	vertices	edges
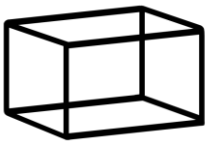			

ESTIMATION

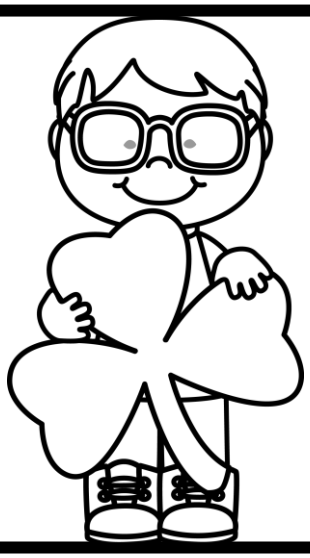

Write the estimation for each addend in the problem. Then solve.

78 ☞

+ 52 ☞ + _____

-100	#	+100
	632	
	451	
	830	
	716	

ADD.

252 + 375	477 + 489

Created by Teaching Second Grade

NAME: _____

Due: _____

March Homework #6

ER, IR, or UR

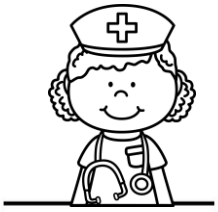

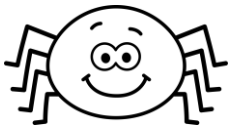

Write the letters for each picture.

_____ _____

_____ _____

INFERENCES

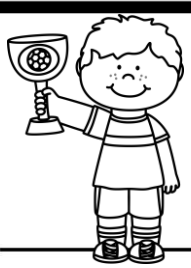

Read the sentence. What can you infer?

Joey crossed the finish line. The man handed him a trophy.

_____

_____

_____

ADJECTIVES

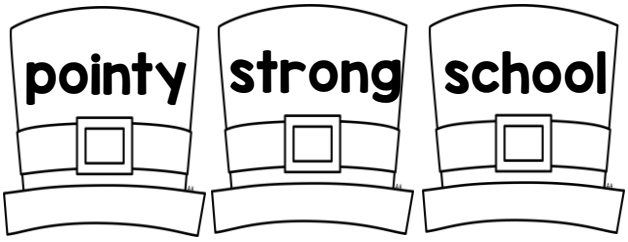

Color the ADJECTIVES below.

SHADES OF MEANING

Write the 2 other shades of meaning for each word.

mad difficult tricky enraged

hard		
angry		

EXPANDED FORM

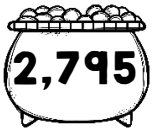

Write the expanded form for each number.

1. _____ + _____ + _____ + _____ = _____

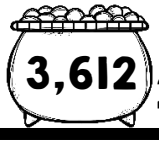

2. _____ + _____ + _____ + _____ = _____

PERIMETER

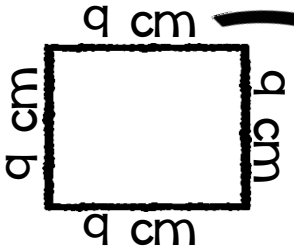

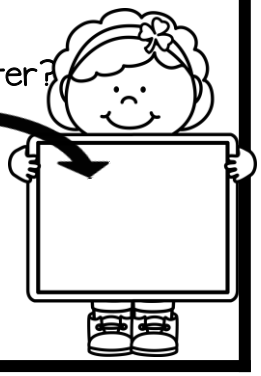

What is the perimeter?

ADD.

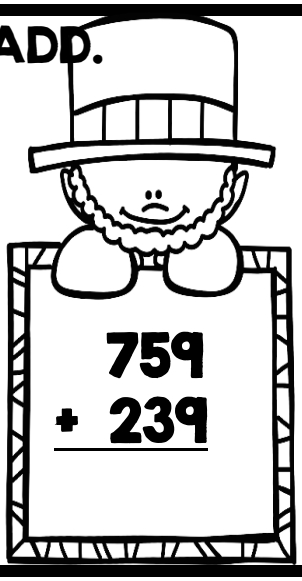

AREA

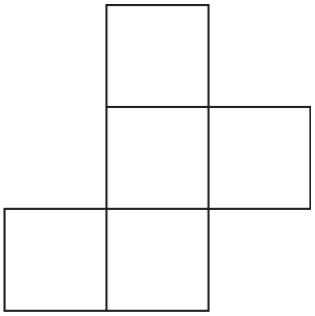

The area of the shape is...

Ⓐ 4

Ⓑ 5

Ⓒ 6

Ⓓ 7

ORDERING NUMBERS

Number the smallest value to greatest value, by writing 1, 2, and 3.

☐ **600 + 90 + 0**

☐ **69 tens 5 ones**

☐ **965**

Created by Teaching Second Grade

NAME:

Due:

March Homework #7

SYLLIBICATION

Divide the words into the correct syllables.

restful

/

table

/

CONTRACTIONS

Write the contraction below.

they have

HOMOPHONES

Write the correct word on the line.

He carried the water in the _____.

pale

pail

-ER and -EST ENDING

Complete the chart below.

WORD	-ER	-EST
soft		
		grumpiest

Write 4 problems in each shamrock to equal the number.

16

18

FRACTIONS

Color in to show the fraction.

$\frac{2}{3}$

PLACE VALUE

What's the value of the underlined digit?

4,573

4000 400 40 4

SHOW $2.53

ADDITION

Rewrite, then solve.

537 + 128

+ _____

Created by Teaching Second Grade

NAME:

Due:

March Homework #8

ABC ORDER

Write the words in ABC Order.

1.

2.

3.

4.

saint
Irish
Patrick
charm

GRAMMAR SORT

Sort the words below.

letter money quiet aim save heavy

nouns	verbs	adjectives

ANTONYMS

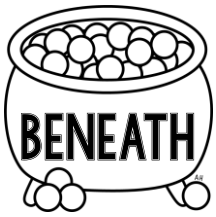

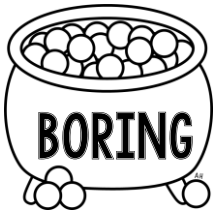

Write an antonym for each word below.

CAPACITY

Color in how many cups =

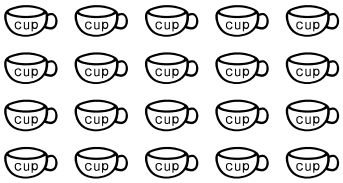

=

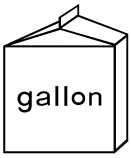

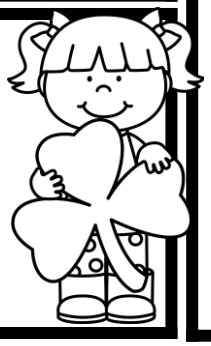

DIFFERENCE

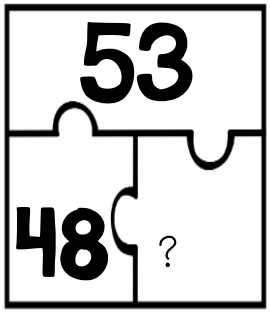

Solve the problem.

Work Space

10 MORE, 10 LESS, 100 MORE 100 LESS

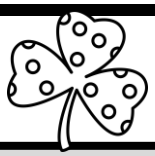

Complete the table.

NUMBER	10 less	10 more	100 less	100 more
263				
427				
639				

Created by Teaching Second Grade

NAME:

Due:

March Homework #9

BOGGLE

Use the letters to find words below. You can only make words with letters that are touching.

t	h	e	g
n	o	t	t
y	r	f	n
e	a	p	a

1.	2.	3.
4.	5.	6.
7.	8.	9.

IDIOMS

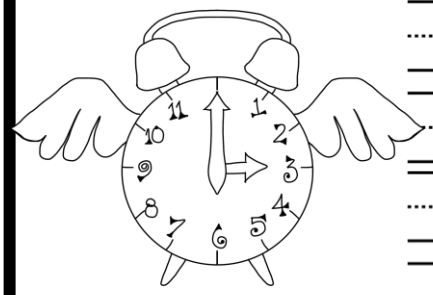

What does the idiom mean below?

TIME FLIES

IRREGULAR VERBS

Complete the sentence below.

My sister _____ all of the milk.

drank drinked

SHAPES

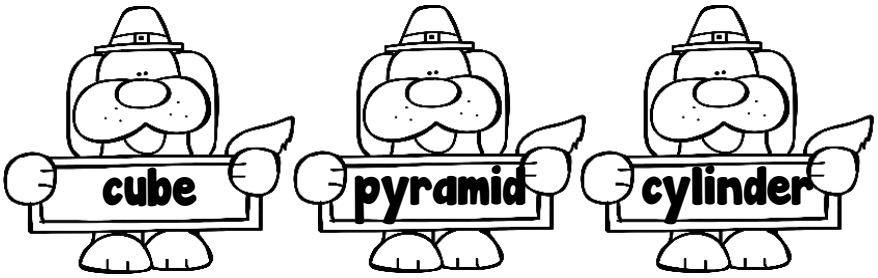

I am made up of 6 squares.

CHECK YOUR ANSWER.

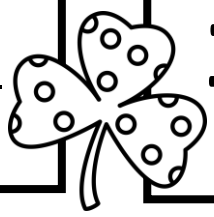

49
+ 62

- ____

True or False?

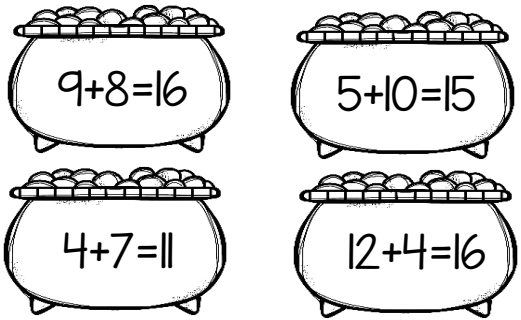

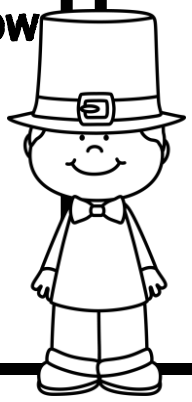

Use color code below.

TRUE: GREEN FALSE: YELLOW

ARRAYS

Draw an array to represent the word problem.

I see 5 rows of 6 four leaf clovers. How many clovers do I see? Draw an array.

Created by Teaching Second Grade

NAME:

Due:

March Homework #10

MULTIPLE MEANING WORDS

Write a sentence for each picture below.

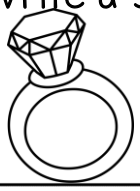

diamond

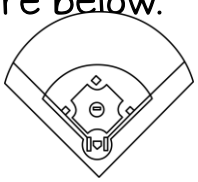

WORD FAMILIES

Write 3 words in the "oat" family.

1.

2.

3.

FIX THE SENTENCE.

jamie spoked to her mom on the fone

3D SHAPES ~ FILL IN THE CHART.

shape	sides	vertices	edges
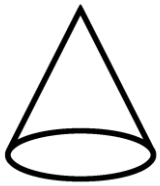			

ESTIMATION

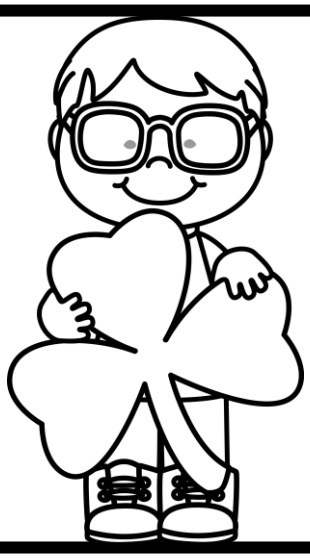

Write the estimation for each addend in the problem. Then solve.

63

+ 29

+ _____

-100	#	+100
	854	
	247	
	953	
	138	

ADD.

524
+ 123

637
+ 529

Created by Teaching Second Grade

NAME:

Due:

March Homework #11

ER, IR, or UR

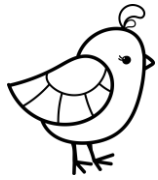

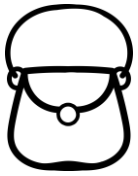

Write the letters for each picture.

_____ _____

_____ _____

INFERENCES

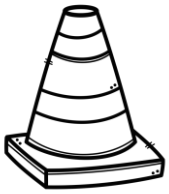

Read the sentence. What can you infer?

Janie was walking on the sidewalk. She didn't see the large orange cone.

_____

_____

_____

ADJECTIVES

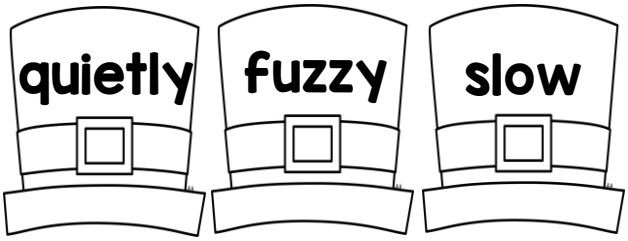

Color the ADJECTIVES below.

SHADES OF MEANING

Write the 2 other shades of meaning for each word.

stunned afraid speechless spooked

shocked		
scared		

EXPANDED FORM

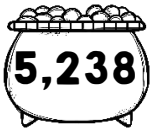

Write the expanded form for each number.

1. _____ + _____ + _____ + _____ = _____

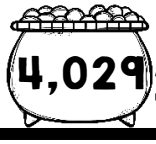

2. _____ + _____ + _____ + _____ = _____

PERIMETER

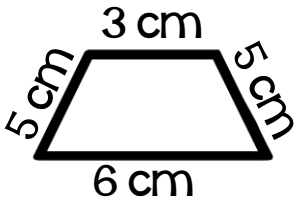

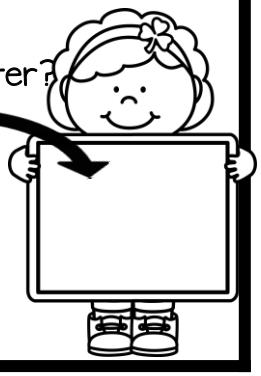

What is the perimeter?

ADD.

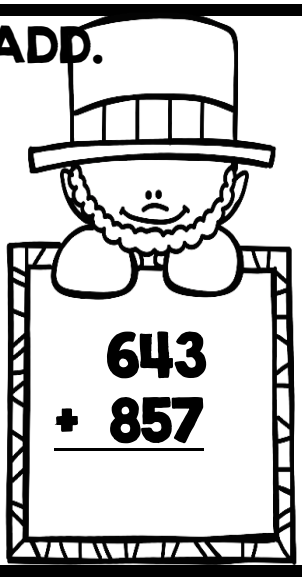

AREA

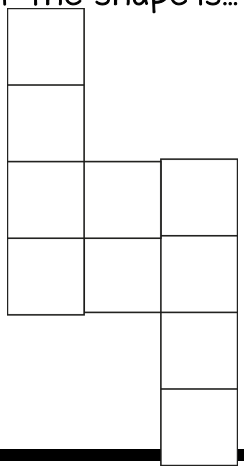

The area of the shape is...

Ⓐ 7

Ⓑ 8

Ⓒ 9

Ⓓ 10

ORDERING NUMBERS

Number the smallest value to greatest value, by writing 1, 2, and 3.

☐ 400 + 30 + 8

☐ 45 tens 3 ones

☐ 384

Created by Teaching Second Grade

NAME:

Due:

March Homework #12

SYLLIBICATION

Divide the words into the correct syllables.

plenty

/

silent

/

CONTRACTIONS

Write the contraction below.

would not

HOMOPHONES

Write the correct word on the line.

She _____ pizza for lunch.

ate

eight

-ER and -EST ENDING

Complete the chart below.

WORD	-ER	-EST
	kinder	
full		

Write 4 problems in each shamrock to equal the number.

20

21

FRACTIONS

Color in to show the fraction.

1

2

ADDITION

Rewrite, then solve.

527 + 638

+ _____

PLACE VALUE

What's the value of the underlined digit?

8,173

7000 700 70 7

SHOW $1.86

Created by Teaching Second Grade

NAME:

Due:

March Homework #13

ABC ORDER

Write the words in ABC Order.

1.

2.

3.

4.

March
basketball
sweet
sixteen

GRAMMAR SORT

Sort the words below.

juicy **mother**
create **cuddly**
water **decide**

nouns	verbs	adjectives

ANTONYMS

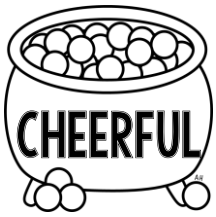

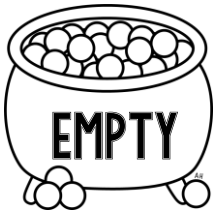

Write an antonym for each word below.

CAPACITY

Color in how many quarts =

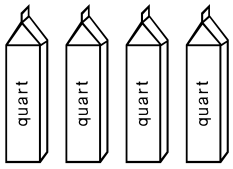

=

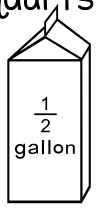

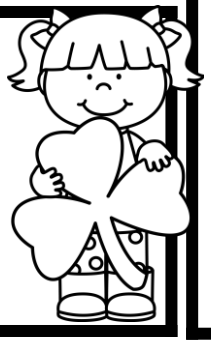

DIFFERENCE

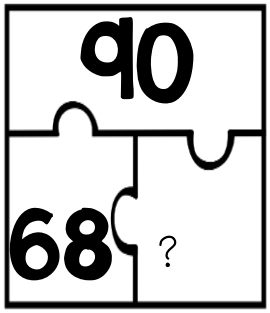

Solve the problem.

Work Space

10 MORE, 10 LESS, 100 MORE 100 LESS

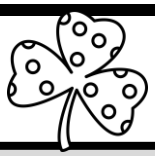

Complete the table.

NUMBER	10 less	10 more	100 less	100 more
748				
359				
207				

Created by Teaching Second Grade

NAME:

Due:

March Homework #14

BOGGLE

Use the letters to find words below. You can only make words with letters that are touching.

s	t	e	p
a	o	i	c
y	r	f	k
e	t	o	m

1.	2.	3.
4.	5.	6.
7.	8.	9.

IDIOMS

What does the idiom mean below?

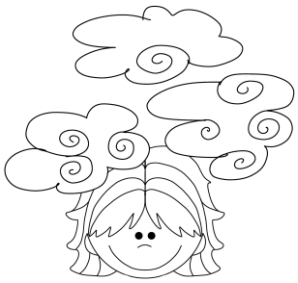

HEAD IN THE CLOUDS

IRREGULAR VERBS

Complete the sentence below.

The child _____ to cry when he fell down.

beginned began

SHAPES

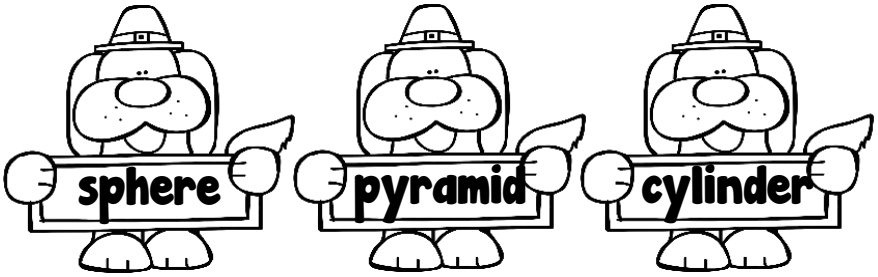

I am made up of 2 circles.

CHECK YOUR ANSWER.

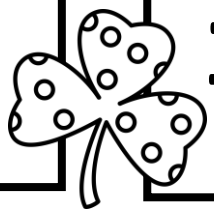

63
+ 59

- ____

True or False?

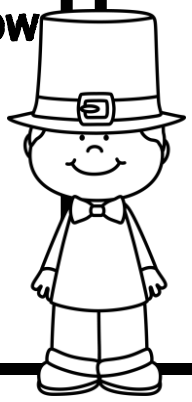

Use color code below.

TRUE: GREEN FALSE: YELLOW

6+5=11

7+8=15

9+3=13

13+4=18

ARRAYS

Draw an array to represent the word problem.

I see 2 rows of 7 desks. How many desks do I see? Draw an array.

Created by Teaching Second Grade

NAME:

Due:

March Homework #15

MULTIPLE MEANING WORDS

Write a sentence for each picture below.

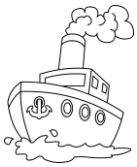

ship

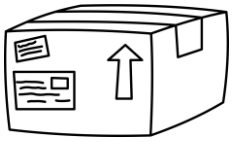

WORD FAMILIES

Write 3 words in the "eat" family.

1.

2.

3.

FIX THE SENTENCE.

the cat jumped over the high fence said Jane

3D SHAPES ~ FILL IN THE CHART.

shape	sides	vertices	edges
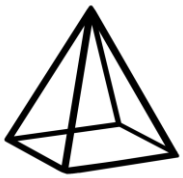			

ESTIMATION

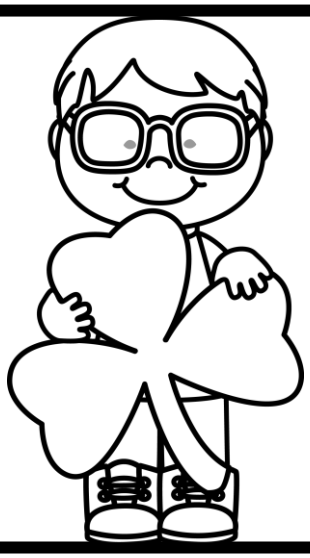

Write the estimation for each addend in the problem. Then solve.

45 → ☞

+ 82 → ☞ + ____

-100	#	+100
	258	
	753	
	192	
	864	

ADD.

752
+ 351

839
+ 147

Created by Teaching Second Grade

NAME: _____

Due: _____

March Homework #16

ER, IR, or UR

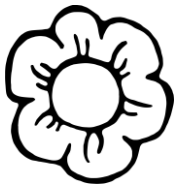

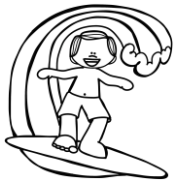

Write the letters for each picture.

_____ _____

_____ _____

INFERENCES

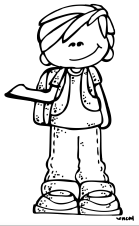

Read the sentence. What can you infer?

Jake got up early and ate breakfast. Next, he grabbed his backpack on his way out.

_____

_____

_____

ADJECTIVES

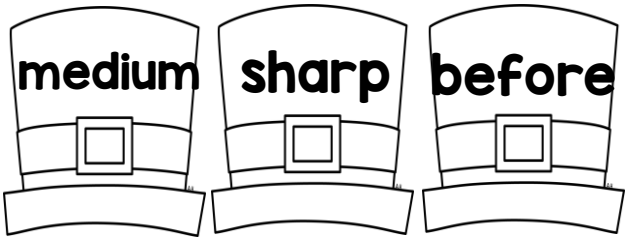

Color the ADJECTIVES below.

SHADES OF MEANING

Write the 2 other shades of meaning for each word.

nasty petite mini horrible

teeny		
awful		

EXPANDED FORM

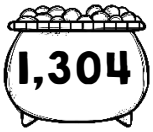

Write the expanded form for each number.

1. _____ + _____ + _____ + _____ = _____

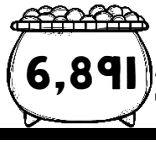

2. _____ + _____ + _____ + _____ = _____

PERIMETER

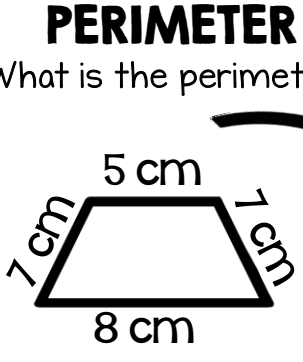

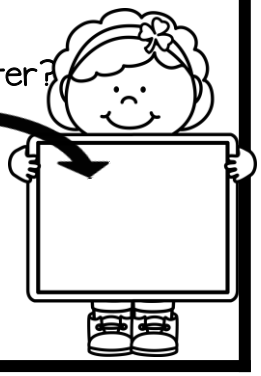

What is the perimeter?

ADD.

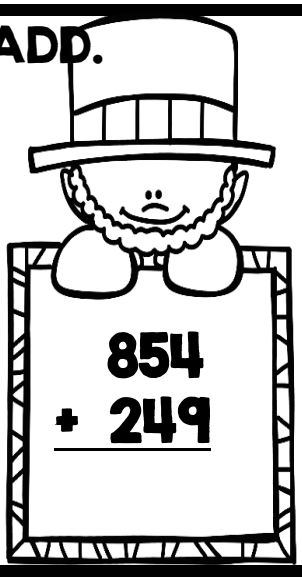

AREA

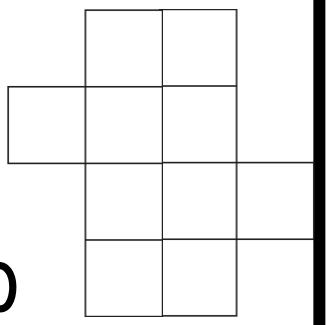

The area of the shape is...

Ⓐ 7

Ⓑ 8

Ⓒ 9

Ⓓ 10

ORDERING NUMBERS

Number the smallest value to greatest value, by writing 1, 2, and 3.

☐ 68 tens 2 ones

☐ 286

☐ 600 + 80 + 3

Created by Teaching Second Grade

NAME:

Due:

March Homework #17

SYLLIBICATION

Divide the words into the correct syllables.

refill

napkin

/ /

CONTRACTIONS

Write the contraction below.

he would

HOMOPHONES

Write the correct word on the line.

The _____ ran into the woods.

dear

deer

-ER and -EST ENDING

Complete the chart below.

WORD	-ER	-EST
quick		
full		

Write 4 problems in each shamrock to equal the number.

22

23

FRACTIONS

Color in to show the fraction.

$\frac{1}{2}$

PLACE VALUE

What's the value of the underlined digit?

9,204

2000 200 20 2

SHOW $3.67

ADDITION

Rewrite, then solve.

487 + 695

+ _____

Created by Teaching Second Grade

NAME:

Due:

March Homework #18

ABC ORDER

Write the words in ABC Order.

1.

2.

3.

4.

Spring
Rainy
Sunshine
umbrella

GRAMMAR SORT

Sort the words below.

gather **table**
raise **shy**
wide **garden**

nouns	verbs	adjectives

ANTONYMS

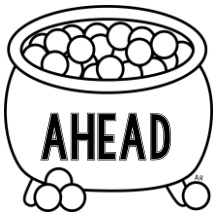

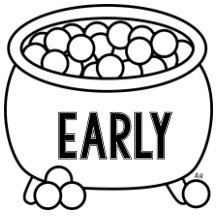

Write an antonym for each word below.

CAPACITY

Color in how many cups =

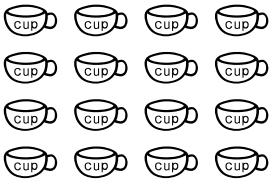

=

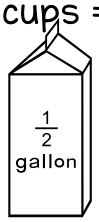

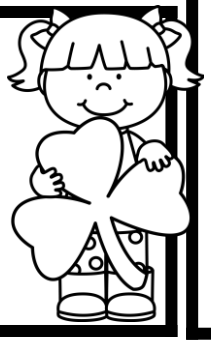

DIFFERENCE

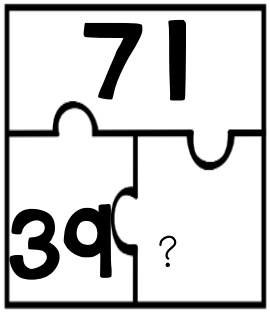

Solve the problem.

Work Space

10 MORE, 10 LESS, 100 MORE 100 LESS

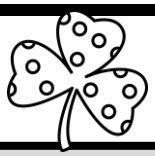

Complete the table.

NUMBER	10 less	10 more	100 less	100 more
457				
362				
890				

Created by Teaching Second Grade

NAME:

Due:

March Homework #19

BOGGLE

Use the letters to find words below. You can only make words with letters that are touching.

p	l	e	s
a	o	o	c
y	b	r	k
e	t	e	a

1.	2.	3.
4.	5.	6.
7.	8.	9.

IDIOMS

What does the idiom mean below?

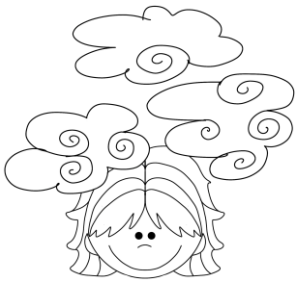

HEAD IN THE CLOUDS

IRREGULAR VERBS

Complete the sentence below.

My sister _____ all of the milk.

drank drinked

SHAPES

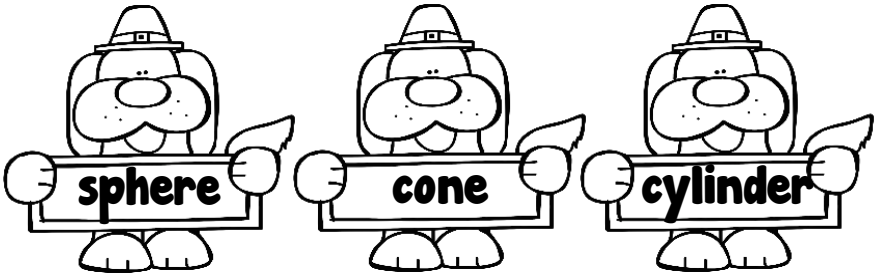

I have 1 flat side and I can roll.

CHECK YOUR ANSWER.

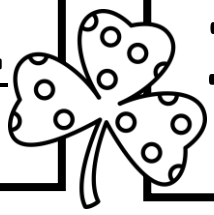

$$\begin{array}{r} 27 \\ +\ 74 \\ \hline \end{array}$$

- _____

True or False?

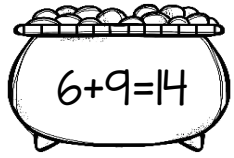

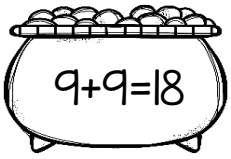

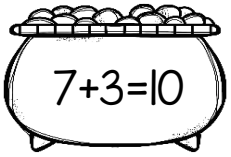

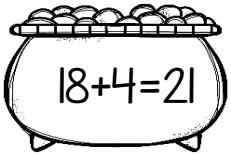

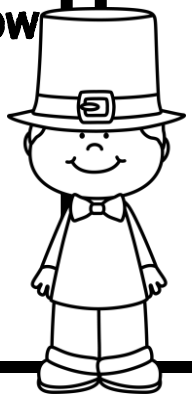

Use color code below.

TRUE: GREEN FALSE: YELLOW

ARRAYS

Draw an array to represent the word problem.

I see 3 rows of 9 flowers. How many flowers do I see? Draw an array.

Created by Teaching Second Grade

NAME:

Due:

March Homework #20

MULTIPLE MEANING WORDS

Write a sentence for each picture below.

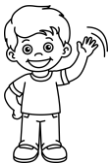

wave

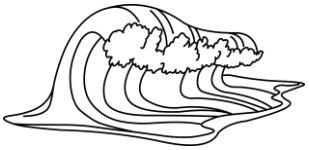

WORD FAMILIES

Write 3 words in the "urt" family.

1.

2.

3.

FIX THE SENTENCE.

i was born on March 18 2009

3D SHAPES ~ FILL IN THE CHART.

shape	sides	vertices	edges
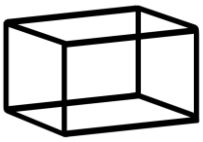			

ESTIMATION

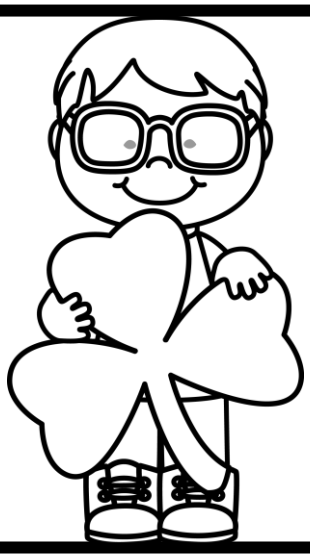

Write the estimation for each addend in the problem. Then solve.

91 → ☞

+ 18 → ☞ + _____

-100	#	+100
	428	
	739	
	621	
	809	

ADD.

428 + 358	942 + 638

Created by Teaching Second Grade

March Daily Homework

© Tracy Glover @ Teaching Second Grade

Terms of Use:

All rights reserved. Purchase of this item entitles only the purchaser the right to reproduce the pages for classroom use only. Duplication for an entire school (system) or commercial purposes is strictly forbidden without written permission from the author. Copying any part of this product and placing it on the internet, in any form (not even on a personal / classroom website) is strictly forbidden. This is a violation of the Digital Millennium Copyright ACT or DMCA. These items can and will be traced back to the publishing site.

NAME:

March Morning Work #1

ER, IR, or UR

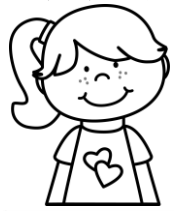

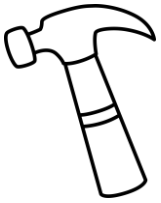

Write the letters for each picture.

_____ _____

_____ _____

INFERENCES

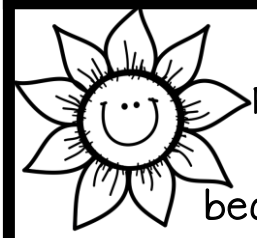

Read the sentence. What can you infer?

The flowers were starting to bloom because the weather was getting warmer.

_____

_____

_____

_____

ADJECTIVES

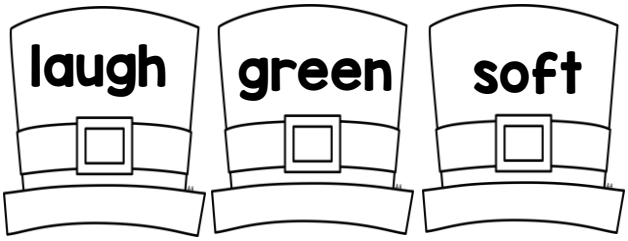

Color the ADJECTIVES below.

SHADES OF MEANING

Write the 2 other shades of meaning for each word.

little leap jump tiny

hop		
small		

EXPANDED FORM

Write the expanded form for each number.

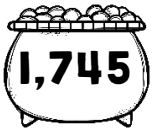

1. _____ + _____ + _____ + _____ = _____

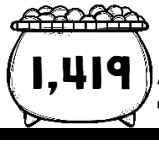

2. _____ + _____ + _____ + _____ = _____

PERIMETER

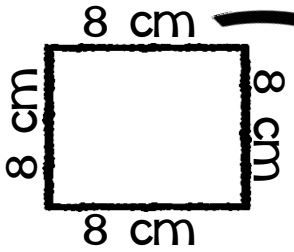

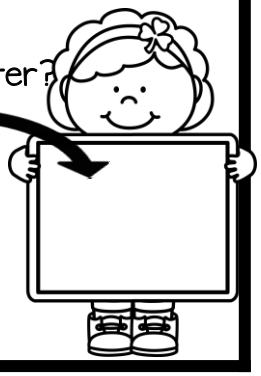

What is the perimeter?

ADD.

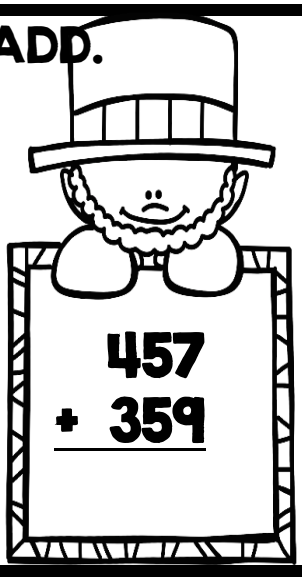

457
+ 359

AREA

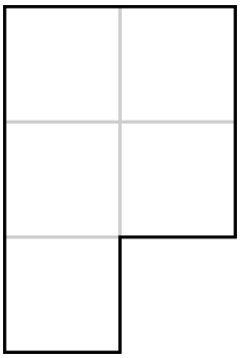

The area of the shape is...

Ⓐ 4
Ⓑ 5
Ⓒ 6
Ⓓ 7

ORDERING NUMBERS

Number the smallest value to greatest value, by writing 1, 2, and 3.

☐ 400 + 70 + 5

☐ 47 tens

☐ 457

Created by Teaching Second Grade

NAME:

March Morning Work #2

SYLLIBICATION

Divide the words into the correct syllables.

crying

/

mistake

/

CONTRACTIONS

Write the contraction below.

must not

HOMOPHONES

Write the correct word on the line.

I _____ the answer to that question.

new

knew

-ER and -EST ENDING

Complete the chart below.

WORD	-ER	-EST
sweet		
	sillier	

Write 4 problems in each shamrock to equal the number.

15

17

FRACTIONS

Color in to show the fraction.

$\frac{1}{2}$

PLACE VALUE

What's the value of the underlined digit?

4,573

5000 500 50 5

SHOW $3.25

ADDITION

Rewrite, then solve.

237 + 348

+ _____

Created by Teaching Second Grade

NAME:

March Morning Work #3

ABC ORDER

Write the words in ABC Order.

1.
2.
3.
4.

green
clover
leprechaun
lucky

GRAMMAR SORT

Sort the words below.

dry cloudy
window explore
break brother

nouns	verbs	adjectives

ANTONYMS

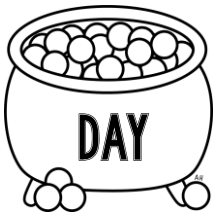

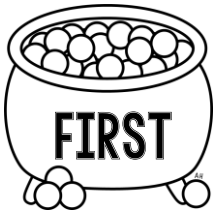

Write an antonym for each word below.

CAPACITY

Color in how many pints =

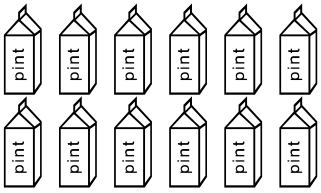

=

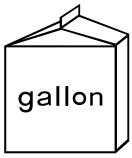

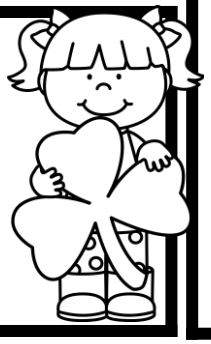

DIFFERENCE

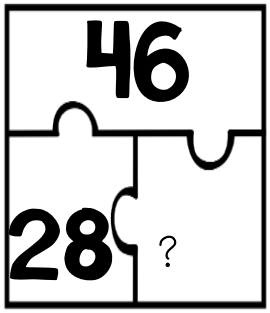

Solve the problem.

Work Space

10 MORE, 10 LESS, 100 MORE 100 LESS

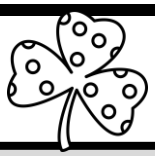

Complete the table.

NUMBER	10 less	10 more	100 less	100 more
347				
582				
621				

Created by Teaching Second Grade

NAME:

March Morning Work #4

BOGGLE

Use the letters to find words below. You can only make words with letters that are touching.

c	h	a	r
n	o	i	t
r	p	f	i
e	a	d	b

1.	2.	3.
4.	5.	6.
7.	8.	9.

IDIOMS

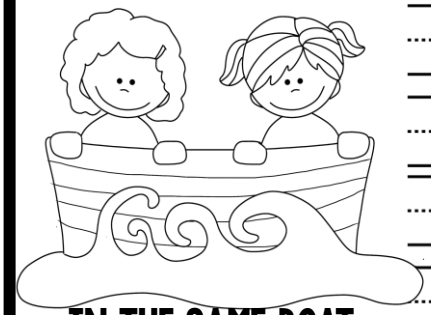

What does the idiom mean below?

IN THE SAME BOAT

IRREGULAR VERBS

Complete the sentence below.

My mom _____ the floor in the kitchen.

sweeped swept

SHAPES

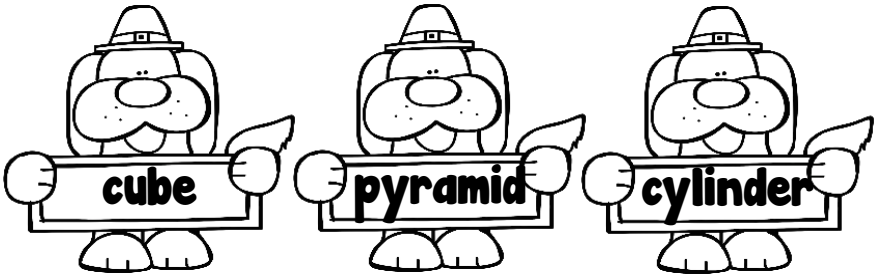

I am made up of 4 triangles and 1 square.

CHECK YOUR ANSWER.

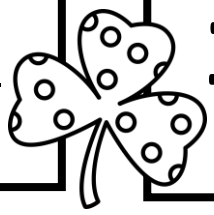

37
+ 56

- ____

True or False?

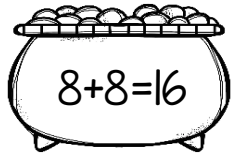

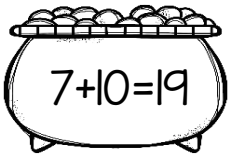

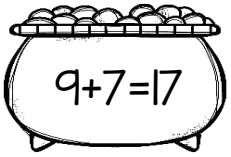

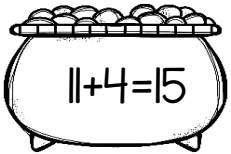

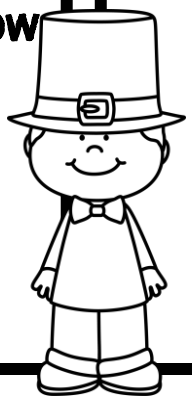

Use color code below.

TRUE: GREEN FALSE: YELLOW

ARRAYS

Draw an array to represent the word problem.

I see 4 rows of 5 pieces of candy. How many pieces of candy do I see? Draw an array.

Created by Teaching Second Grade

NAME:

March Morning Work #5

MULTIPLE MEANING WORDS

Write a sentence for each picture below.

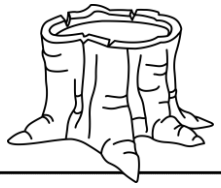

BARK

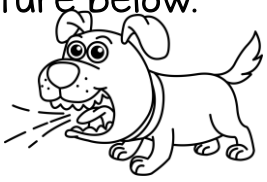

WORD FAMILIES

Write 3 words in the "oke" family.

1.

2.

3.

FIX THE SENTENCE.

i like to eat eggs bacon and pancakes for brekfast

3D SHAPES ~ FILL IN THE CHART.

shape	sides	vertices	edges
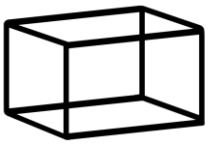			

ESTIMATION

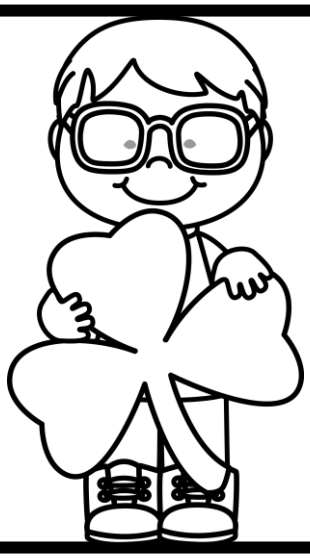

Write the estimation for each addend in the problem. Then solve.

78 ☞

+ 52 ☞ + _____

-100	#	+100
	632	
	451	
	830	
	716	

ADD.

252 + 375	477 + 489

Created by Teaching Second Grade

NAME:

March Morning Work #6

ER, IR, or UR

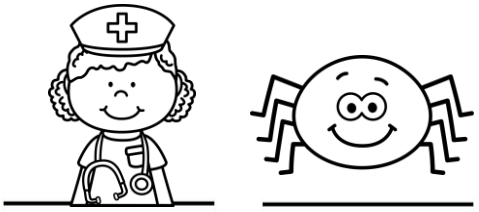

Write the letters for each picture.

INFERENCES

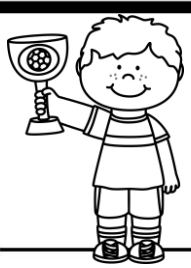

Read the sentence. What can you infer?

Joey crossed the finish line. The man handed him a trophy.

ADJECTIVES

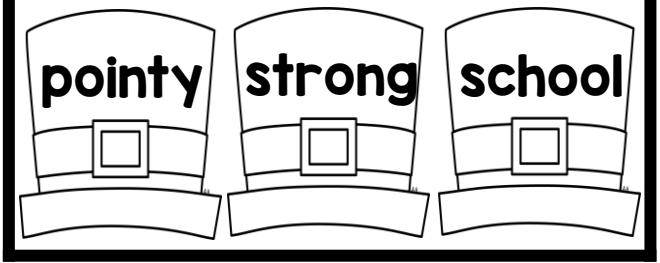

Color the ADJECTIVES below.

SHADES OF MEANING

Write the 2 other shades of meaning for each word.

mad difficult tricky enraged

hard		
angry		

EXPANDED FORM

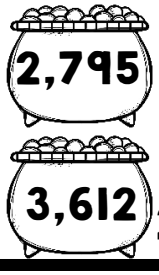

Write the expanded form for each number.

1. _____ + _____ + _____ + _____ = _____

2. _____ + _____ + _____ + _____ = _____

PERIMETER

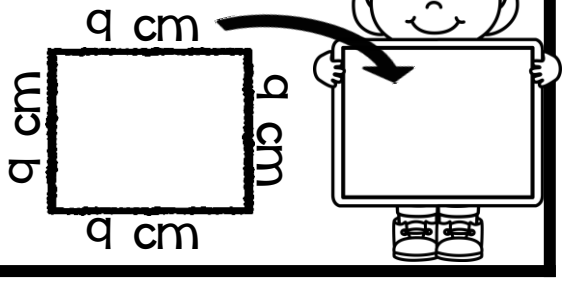

What is the perimeter?

ADD.

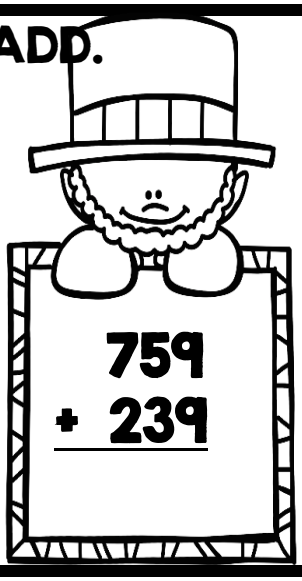

$$\begin{array}{r} 759 \\ +\ 239 \\ \hline \end{array}$$

AREA

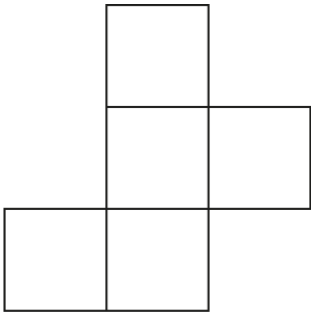

The area of the shape is...

Ⓐ 4

Ⓑ 5

Ⓒ 6

Ⓓ 7

ORDERING NUMBERS

Number the smallest value to greatest value, by writing 1, 2, and 3.

☐ **600 + 90 + 0**

☐ **69 tens 5 ones**

☐ **965**

Created by Teaching Second Grade

NAME:

March Morning Work #7

SYLLIBICATION

Divide the words into the correct syllables.

restful

/

table

/

CONTRACTIONS

Write the contraction below.

they have

HOMOPHONES

Write the correct word on the line.

He carried the water in the _____.

pale

pail

-ER and -EST ENDING

Complete the chart below.

WORD	-ER	-EST
soft		
		grumpiest

Write 4 problems in each shamrock to equal the number.

16

18

FRACTIONS

Color in to show the fraction.

$\frac{2}{3}$

PLACE VALUE

What's the value of the underlined digit?

4,573

4000 400 40 4

SHOW $2.53

ADDITION

Rewrite, then solve.

537 + 128

+ _____

Created by Teaching Second Grade

NAME:

March Morning Work #8

ABC ORDER

Write the words in ABC Order.

1.
2.
3.
4.

saint
Irish
Patrick
charm

GRAMMAR SORT

Sort the words below.

letter money quiet aim save heavy

nouns	verbs	adjectives

ANTONYMS

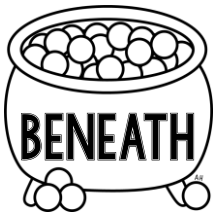

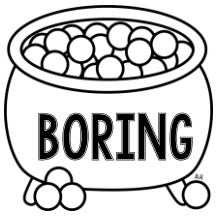

Write an antonym for each word below.

CAPACITY

Color in how many cups =

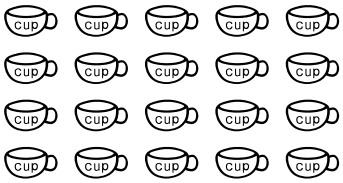

=

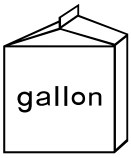

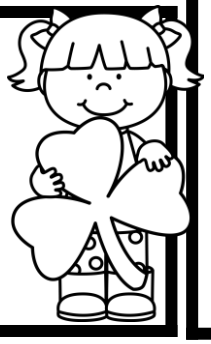

DIFFERENCE

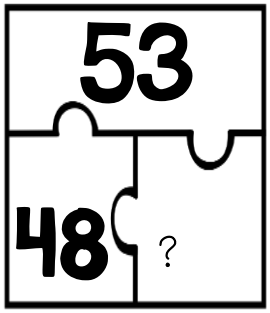

Solve the problem.

Work Space

10 MORE, 10 LESS, 100 MORE 100 LESS

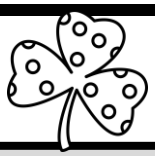

Complete the table.

NUMBER	10 less	10 more	100 less	100 more
263				
427				
639				

Created by Teaching Second Grade

NAME:

March Morning Work #9

BOGGLE

Use the letters to find words below. You can only make words with letters that are touching.

t	h	e	g
n	o	t	t
y	r	f	n
e	a	p	a

1.	2.	3.
4.	5.	6.
7.	8.	9.

IDIOMS

What does the idiom mean below?

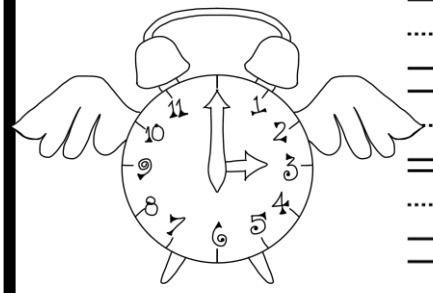

TIME FLIES

IRREGULAR VERBS

Complete the sentence below.

My sister _____ all of the milk.

drank drinked

SHAPES

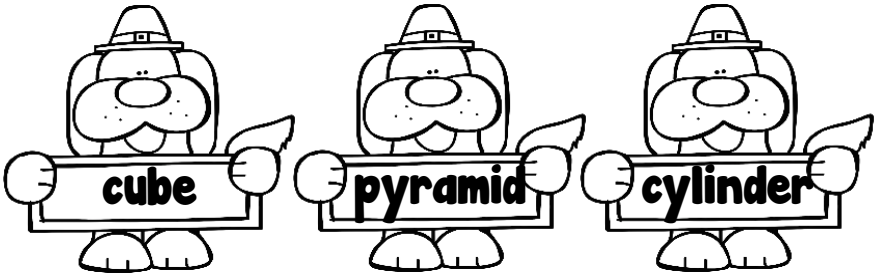

I am made up of 6 squares.

CHECK YOUR ANSWER.

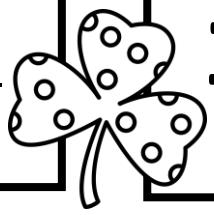

49
+ 62

- ____

True or False?

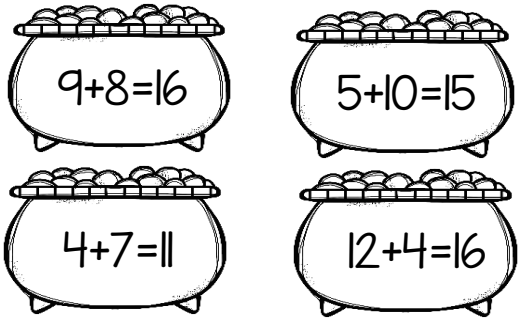

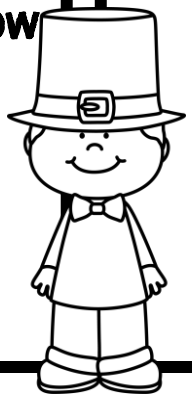

Use color code below.

TRUE: GREEN FALSE: YELLOW

ARRAYS

Draw an array to represent the word problem.

I see 5 rows of 6 four leaf clovers. How many clovers do I see? Draw an array.

Created by Teaching Second Grade

NAME:

March Morning Work #10

MULTIPLE MEANING WORDS

Write a sentence for each picture below.

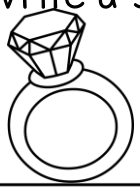

diamond

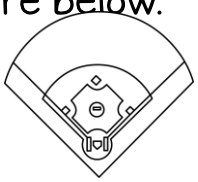

WORD FAMILIES

Write 3 words in the "oat" family.

1.

2.

3.

FIX THE SENTENCE.

jamie spoked to her mom on the fone

3D SHAPES ~ FILL IN THE CHART.

shape	sides	vertices	edges
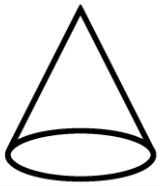			

ESTIMATION

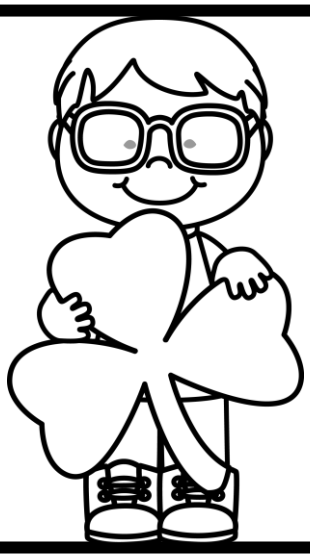

Write the estimation for each addend in the problem. Then solve.

63 ☞

+ 29 ☞ + _____

-100	#	+100
	854	
	247	
	953	
	138	

ADD.

524 + 123	637 + 529

Created by Teaching Second Grade

NAME:

March Morning Work #11

ER, IR, or UR

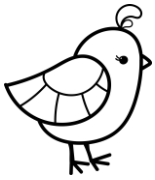

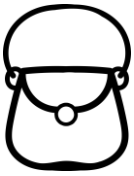

Write the letters for each picture.

_____ _____

_____ _____

INFERENCES

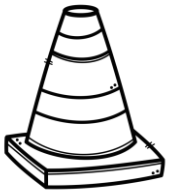

Read the sentence. What can you infer?

Janie was walking on the sidewalk. She didn't see the large orange cone.

_____

_____

_____

ADJECTIVES

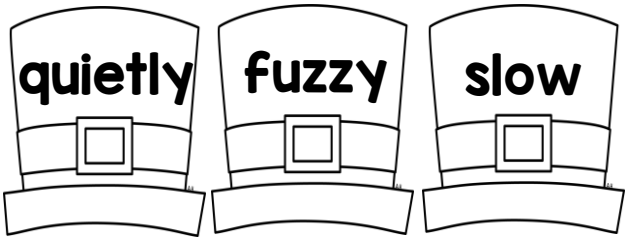

Color the ADJECTIVES below.

SHADES OF MEANING

Write the 2 other shades of meaning for each word.

stunned afraid speechless spooked

shocked		
scared		

EXPANDED FORM

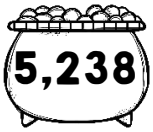

Write the expanded form for each number.

1. _____ + _____ + _____ + _____ = _____

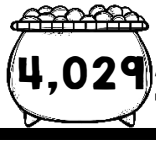

2. _____ + _____ + _____ + _____ = _____

PERIMETER

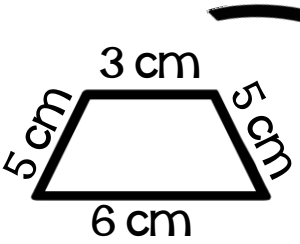

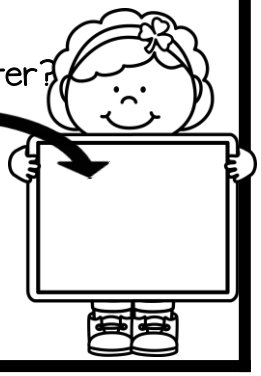

What is the perimeter?

ADD.

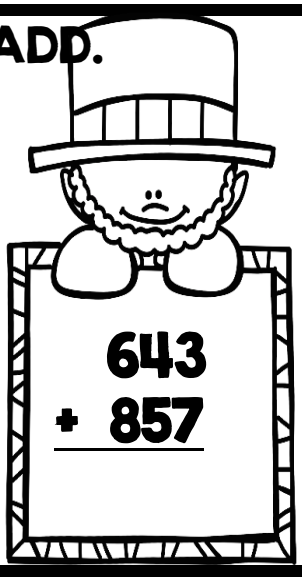

AREA

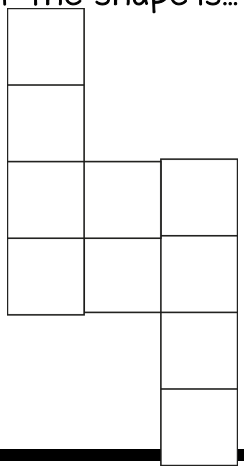

The area of the shape is...

Ⓐ 7

Ⓑ 8

Ⓒ 9

Ⓓ 10

ORDERING NUMBERS

Number the smallest value to greatest value, by writing 1, 2, and 3.

☐ **400 + 30 + 8**

☐ **45 tens 3 ones**

☐ **384**

Created by Teaching Second Grade

NAME:

March Morning Work #12

SYLLIBICATION

Divide the words into the correct syllables.

plenty

/

silent

/

CONTRACTIONS

Write the contraction below.

would not

HOMOPHONES

Write the correct word on the line.

She _____ pizza for lunch.

ate

eight

-ER and -EST ENDING

Complete the chart below.

WORD	-ER	-EST
	kinder	
full		

Write 4 problems in each shamrock to equal the number.

20

21

FRACTIONS

Color in to show the fraction.

$\frac{1}{2}$

PLACE VALUE

What's the value of the underlined digit?

8,173

7000 700 70 7

SHOW $1.86

ADDITION

Rewrite, then solve.

527 + 638

+ _____

Created by Teaching Second Grade

NAME:

March Morning Work #13

ABC ORDER

Write the words in ABC Order.

1.
2.
3.
4.

March
basketball
sweet
sixteen

GRAMMAR SORT

Sort the words below.

juicy mother
create cuddly
water decide

nouns	verbs	adjectives

ANTONYMS

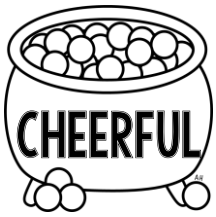

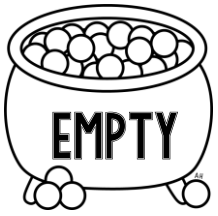

Write an antonym for each word below.

CAPACITY

Color in how many quarts =

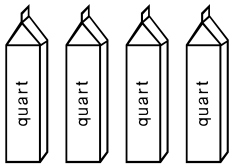

=

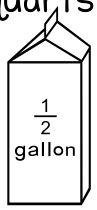

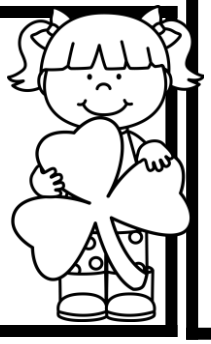

DIFFERENCE

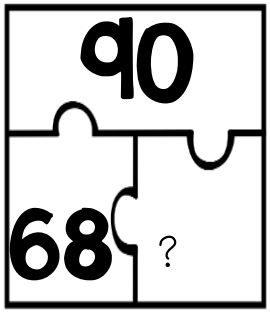

Solve the problem.

Work Space

10 MORE, 10 LESS, 100 MORE 100 LESS

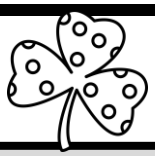

Complete the table.

NUMBER	10 less	10 more	100 less	100 more
748				
359				
207				

Created by Teaching Second Grade

NAME:

March Morning Work #14

BOGGLE

Use the letters to find words below. You can only make words with letters that are touching.

s	t	e	p
a	o	i	c
y	r	f	k
e	t	o	m

1.	2.	3.
4.	5.	6.
7.	8.	9.

IDIOMS

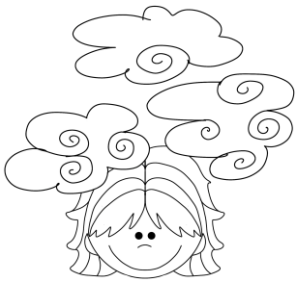

What does the idiom mean below?

HEAD IN THE CLOUDS

_____

IRREGULAR VERBS

Complete the sentence below.

The child _____ to cry when he fell down.

beginned began

SHAPES

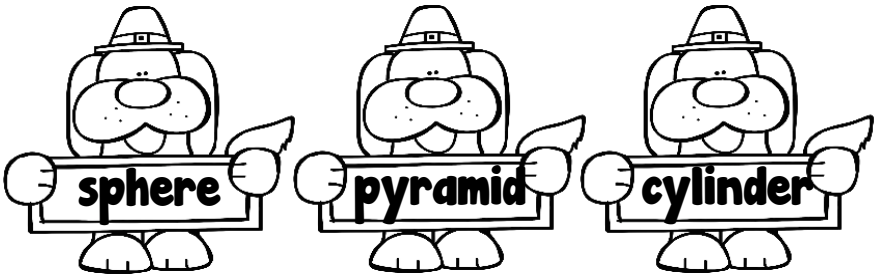

I am made up of 2 circles.

CHECK YOUR ANSWER.

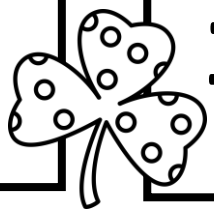

$$\begin{array}{r} 63 \\ +\ 59 \\ \hline \end{array}$$

- _____

True or False?

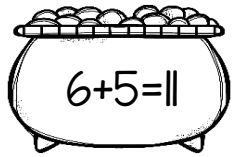

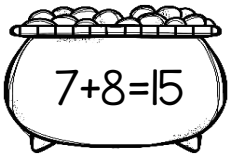

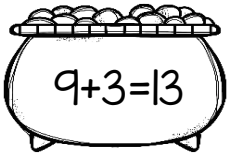

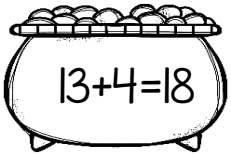

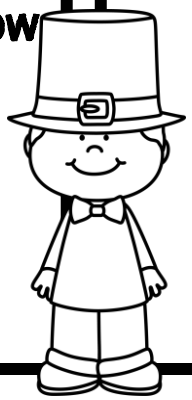

Use color code below.

TRUE: GREEN FALSE: YELLOW

ARRAYS

Draw an array to represent the word problem.

I see 2 rows of 7 desks. How many desks do I see? Draw an array.

Created by Teaching Second Grade

NAME:

March Morning Work #15

MULTIPLE MEANING WORDS

Write a sentence for each picture below.

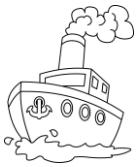

ship

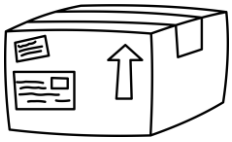

WORD FAMILIES

Write 3 words in the "eat" family.

1.

2.

3.

FIX THE SENTENCE.

the cat jumped over the high fence said Jane

3D SHAPES ~ FILL IN THE CHART.

shape	sides	vertices	edges
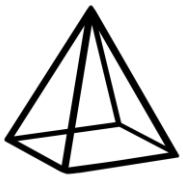			

ESTIMATION

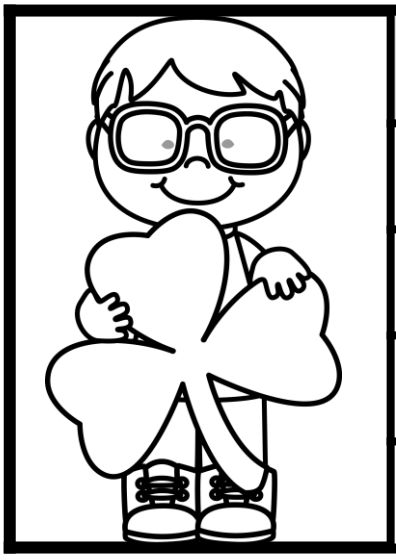

Write the estimation for each addend in the problem. Then solve.

45 → ☞

+ 82 → ☞ + ____

-100	#	+100
	258	
	753	
	192	
	864	

ADD.

752
+ 351

839
+ 147

Created by Teaching Second Grade

NAME:

March Morning Work #16

ER, IR, or UR

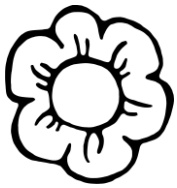

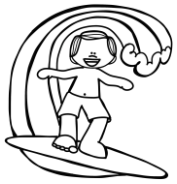

Write the letters for each picture.

_____ _____

_____ _____

INFERENCES

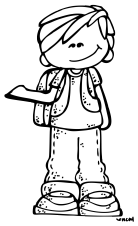

Read the sentence. What can you infer?

Jake got up early and ate breakfast. Next, he grabbed his backpack on his way out.

_____

_____

_____

_____

ADJECTIVES

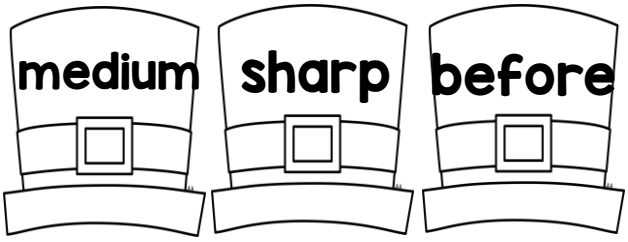

Color the ADJECTIVES below.

SHADES OF MEANING

Write the 2 other shades of meaning for each word.

nasty petite mini horrible

teeny		
awful		

EXPANDED FORM

Write the expanded form for each number.

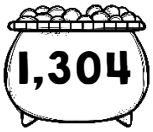

1. _____ + _____ + _____ + _____ = _____

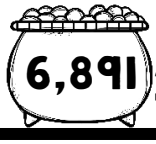

2. _____ + _____ + _____ + _____ = _____

PERIMETER

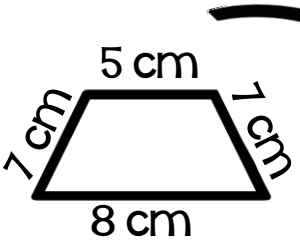

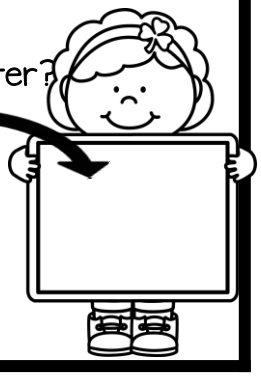

What is the perimeter?

ADD.

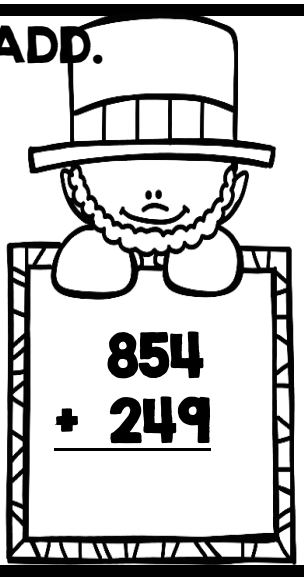

AREA

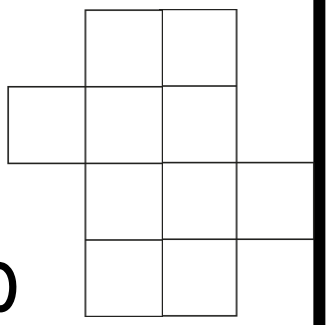

The area of the shape is...

Ⓐ 7

Ⓑ 8

Ⓒ 9

Ⓓ 10

ORDERING NUMBERS

Number the smallest value to greatest value, by writing 1, 2, and 3.

☐ **68 tens 2 ones**

☐ **286**

☐ **600 + 80 + 3**

Created by Teaching Second Grade

NAME:

March Morning Work #17

SYLLIBICATION

Divide the words into the correct syllables.

refill

napkin

/ /

CONTRACTIONS

Write the contraction below.

he would

HOMOPHONES

Write the correct word on the line.

The _____ ran into the woods.

dear

deer

-ER and -EST ENDING

Complete the chart below.

WORD	-ER	-EST
quick		
full		

Write 4 problems in each shamrock to equal the number.

22

23

FRACTIONS

Color in to show the fraction.

$\frac{1}{2}$

PLACE VALUE

What's the value of the underlined digit?

9,204

2000 200 20 2

SHOW $3.67

ADDITION

Rewrite, then solve.

487 + 695

+ _____

Created by Teaching Second Grade

NAME:

March Morning Work #18

ABC ORDER

Write the words in ABC Order.

1.
2.
3.
4.

Spring
Rainy
Sunshine
umbrella

GRAMMAR SORT

Sort the words below.

gather **table**
raise **shy**
wide **garden**

nouns	verbs	adjectives

ANTONYMS

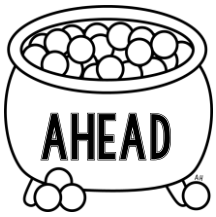

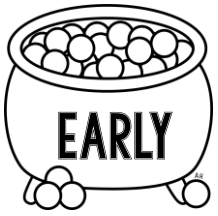

Write an antonym for each word below.

CAPACITY

Color in how many cups =

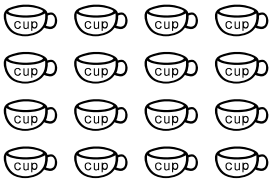

=

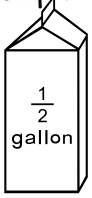

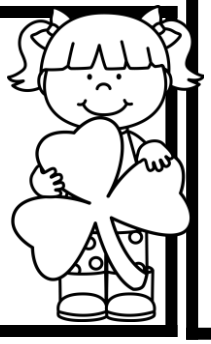

DIFFERENCE

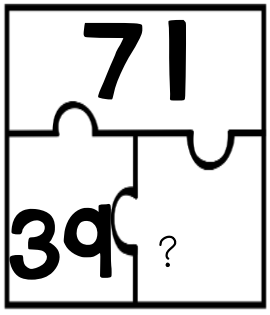

Solve the problem.

Work Space

10 MORE, 10 LESS, 100 MORE 100 LESS

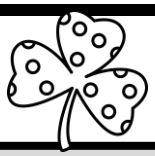

Complete the table.

NUMBER	10 less	10 more	100 less	100 more
457				
362				
890				

Created by Teaching Second Grade

NAME:

March Morning Work #19

BOGGLE

Use the letters to find words below. You can only make words with letters that are touching.

p	l	e	s
a	o	o	c
y	b	r	k
e	t	e	a

1.	2.	3.
4.	5.	6.
7.	8.	9.

IDIOMS

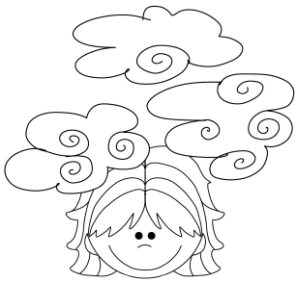

What does the idiom mean below?

HEAD IN THE CLOUDS

IRREGULAR VERBS

Complete the sentence below.

My sister _____ all of the milk.

drank drinked

SHAPES

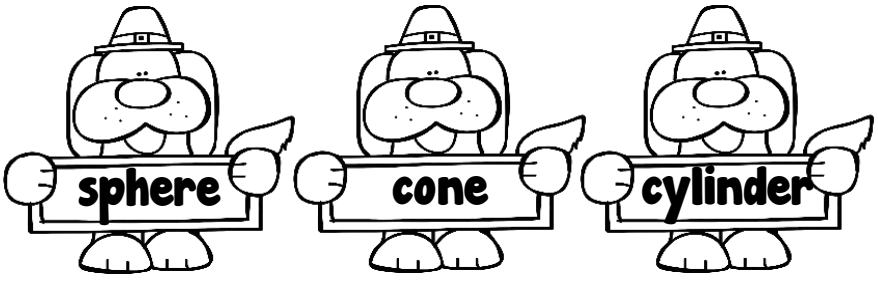

I have 1 flat side and I can roll.

CHECK YOUR ANSWER.

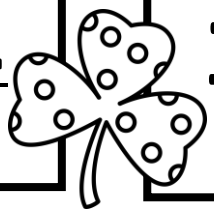

$$\begin{array}{r} 27 \\ +\ 74 \\ \hline \end{array}$$

- _____

True or False?

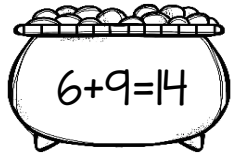

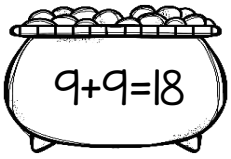

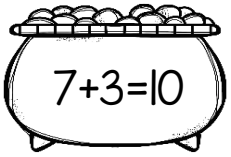

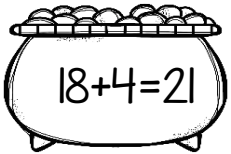

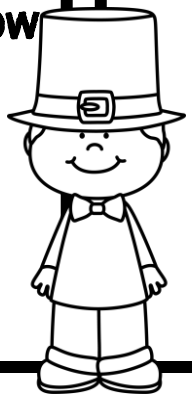

Use color code below.

TRUE: GREEN FALSE: YELLOW

ARRAYS

Draw an array to represent the word problem.

I see 3 rows of 9 flowers. How many flowers do I see? Draw an array.

Created by Teaching Second Grade

NAME:

March Morning Work #20

MULTIPLE MEANING WORDS

Write a sentence for each picture below.

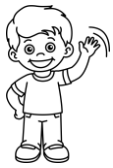

wave

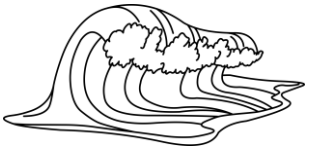

WORD FAMILIES

Write 3 words in the "urt" family.

1.

2.

3.

FIX THE SENTENCE.

i was born on March 18 2009

3D SHAPES ~ FILL IN THE CHART.

shape	sides	vertices	edges
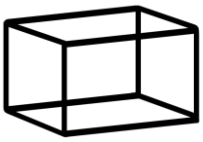			

ESTIMATION

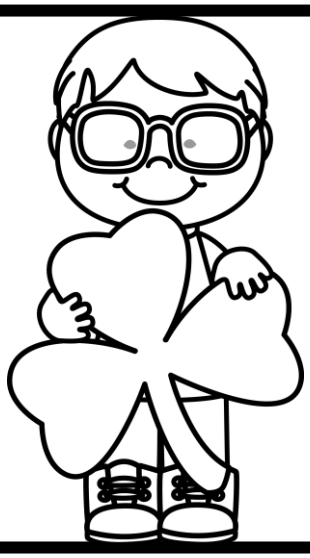

Write the estimation for each addend in the problem. Then solve.

91 → ☞

+ 18 → ☞ + _____

-100	#	+100
	428	
	739	
	621	
	809	

ADD.

428 + 358	942 + 638

Created by Teaching Second Grade

THANK YOU

Graphics and fonts by:

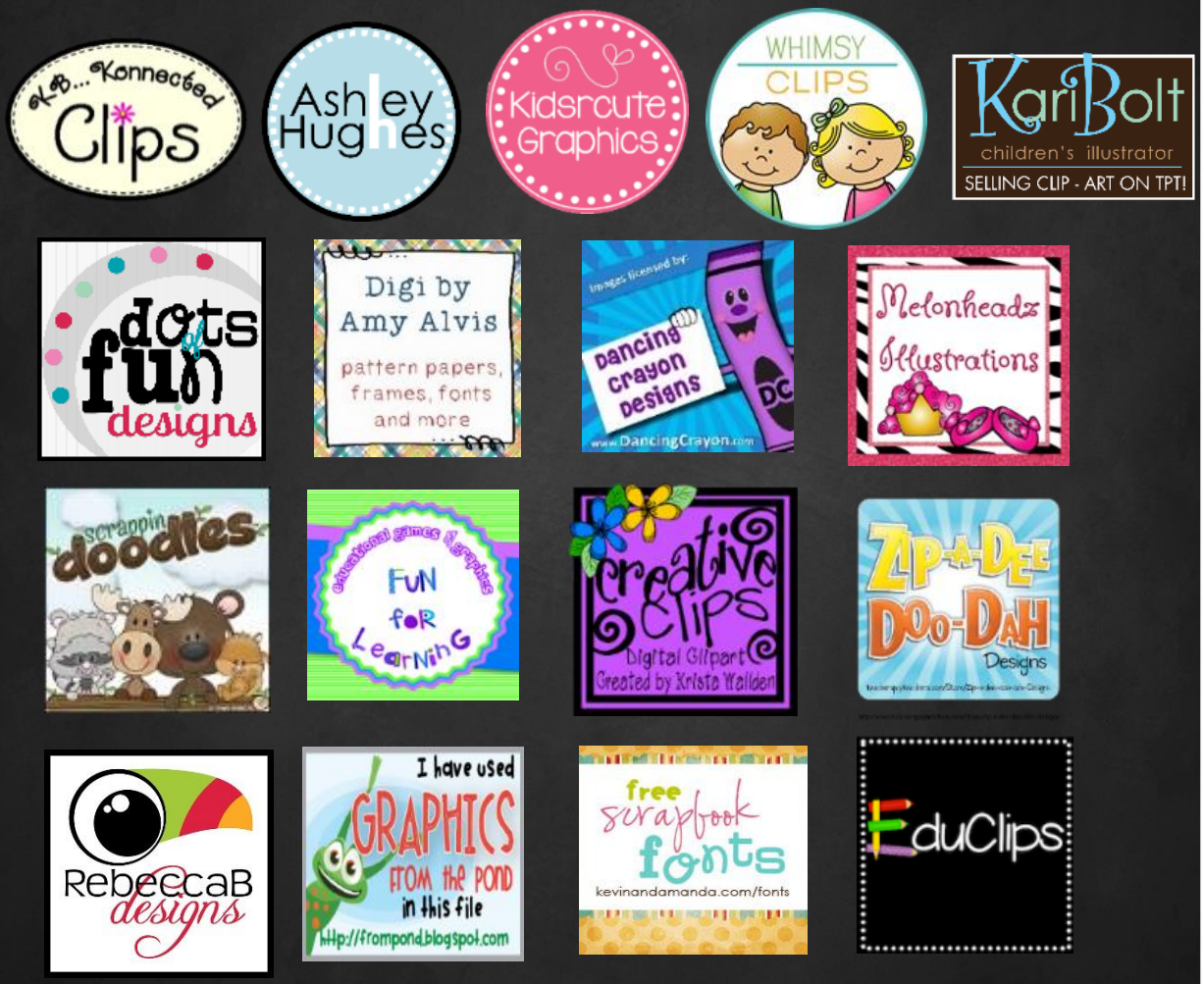

You can visit my store at:

http://www.teacherspayteachers.com/Store/Teaching-Second-Grade